NUMBER LADDERS

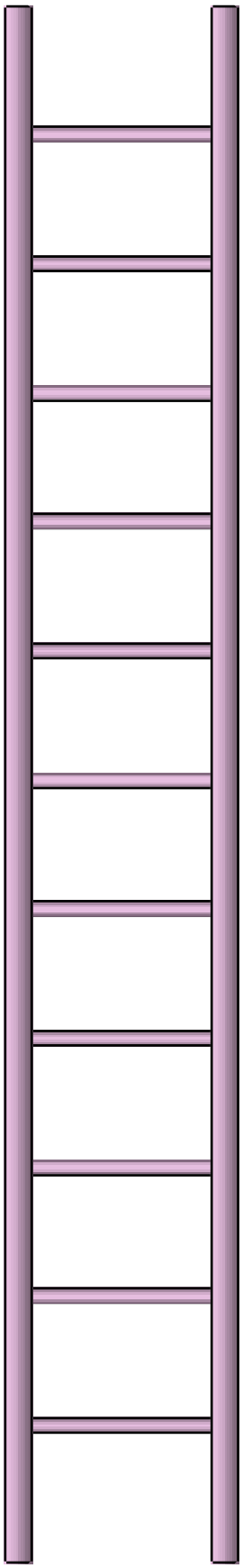

Number Ladders 2

Fill in the missing numbers.

11	13	14
	11	
8		
4	6	7
3	5	6

Number Ladders 3

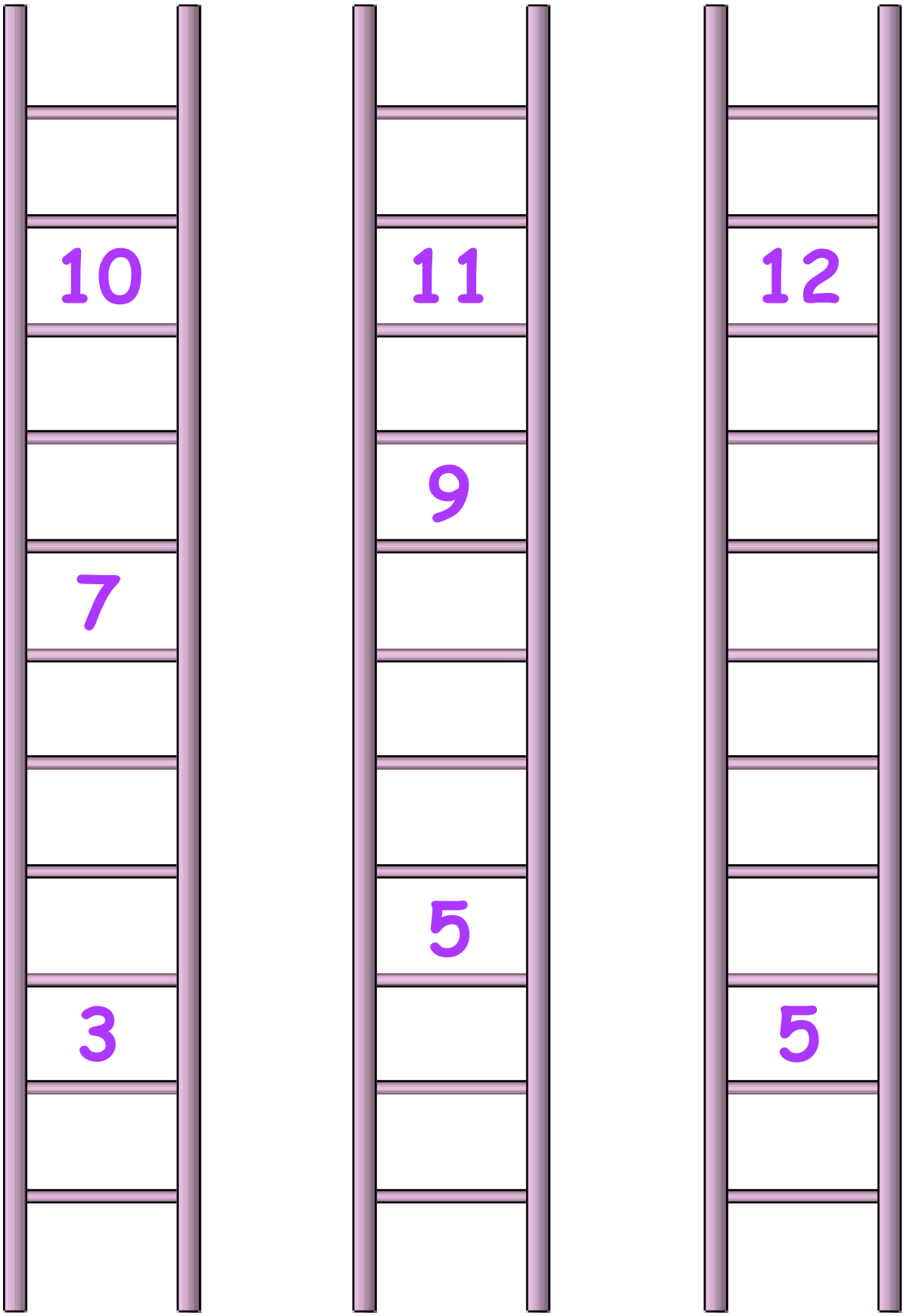

Fill in the missing numbers.

Number Ladders 4

Fill in the missing numbers.

15	17	18
	15	
12		
8	10	11
7	9	10

Number Ladders 5

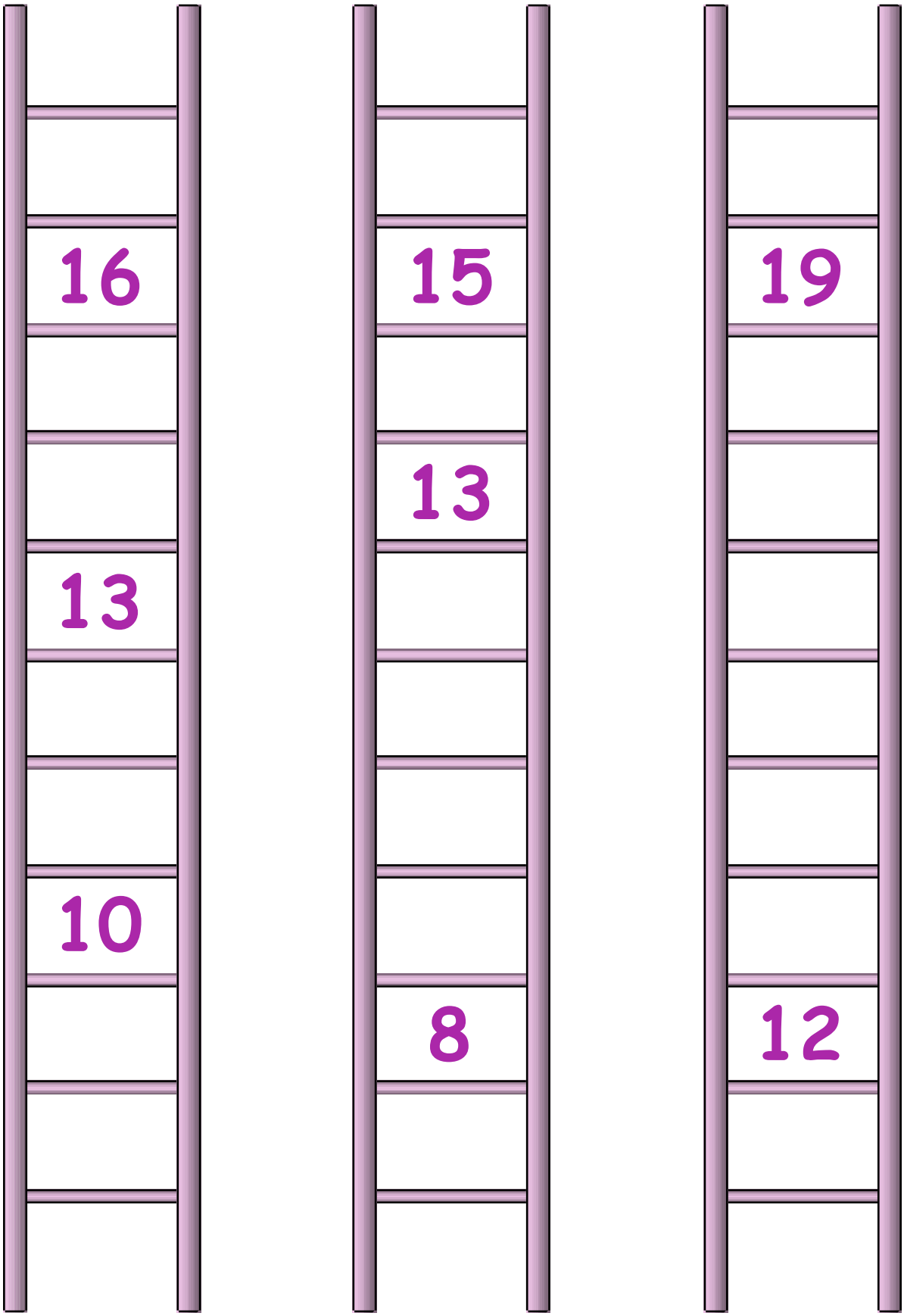

Fill in the missing numbers.

Number Ladders 6

Fill in the missing numbers.

22	25	27
	23	
15	18	20
14	17	19

Number Ladders 7

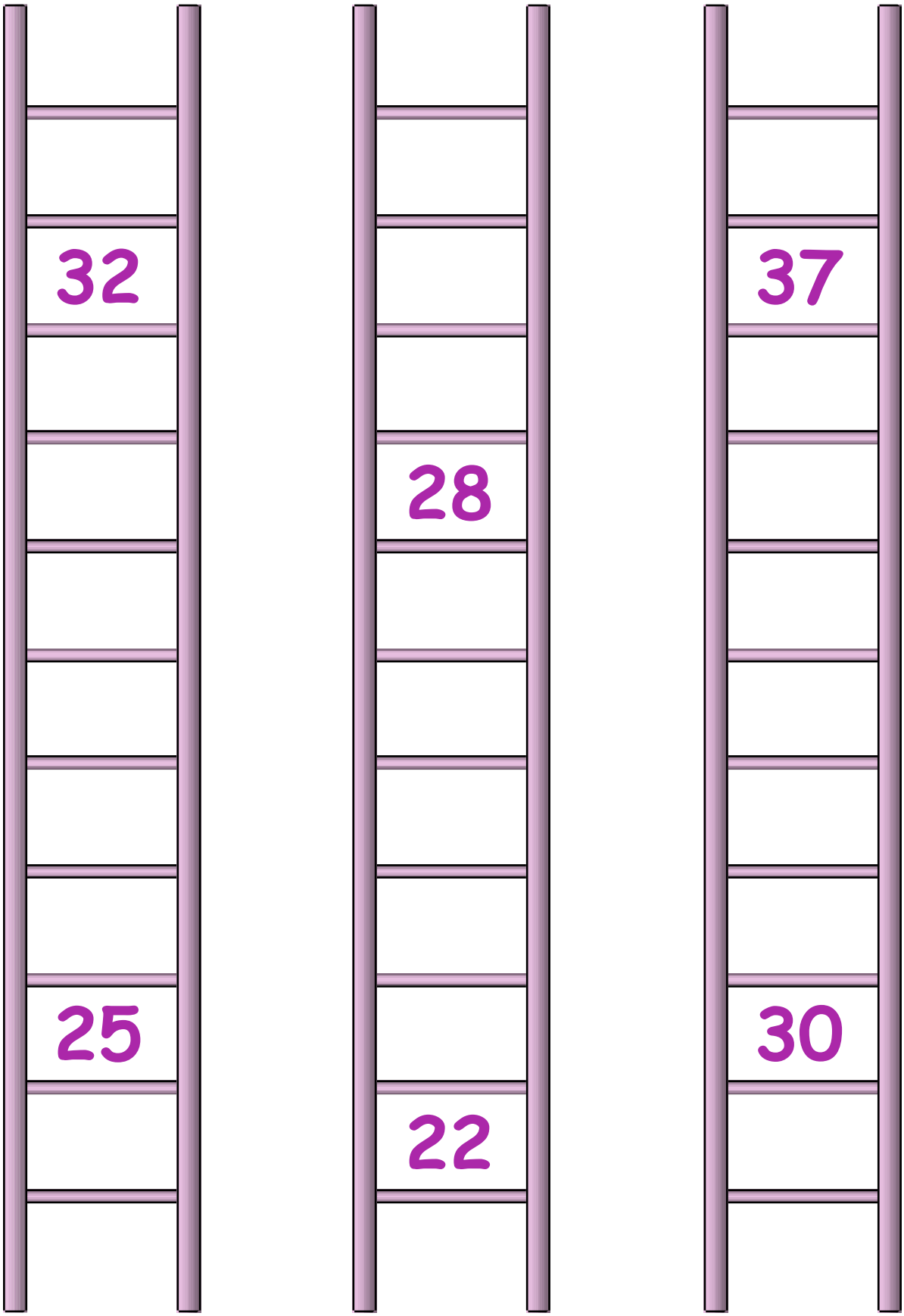

Fill in the missing numbers.

Number Ladders 8

Fill in the missing numbers.

62		97
	38	
55		90
	32	

Number Ladders 9

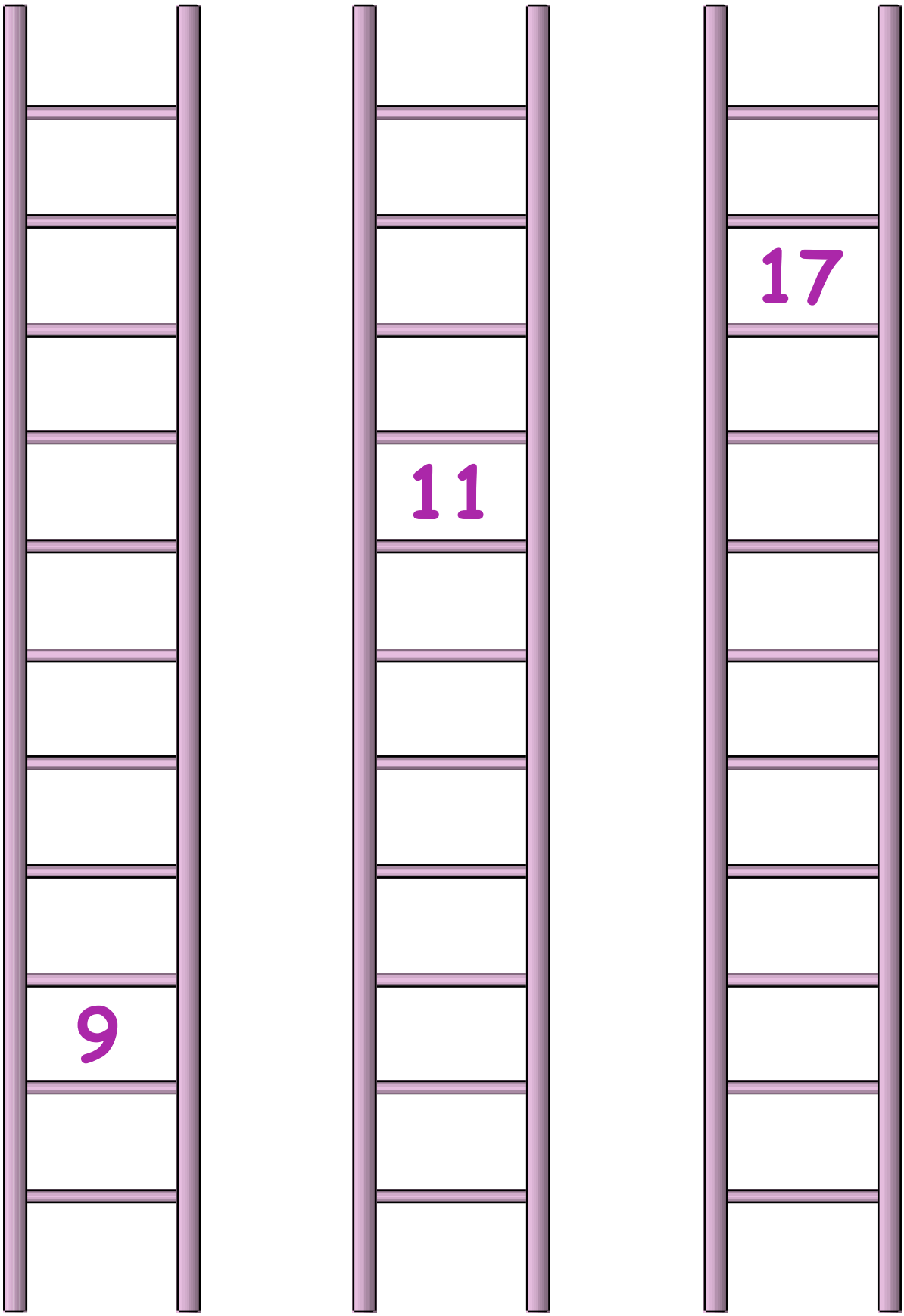

Fill in the missing numbers.